PARAGON CONVENT SCHOOL

SECTOR – 24 B , CHANDIGARH

CH – 10 (BASIC GEOMETRICAL CONCEPTS)

WORKSHEET

CLASS – 3 **SUB – MATHS**

Q-1. Draw the shapes and write their properties-

1.

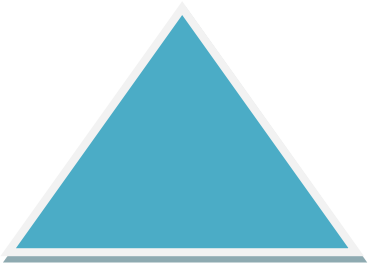

Triangle

1. This is a triangle .
2.. It has 3 sides and 3 vertices.

2.

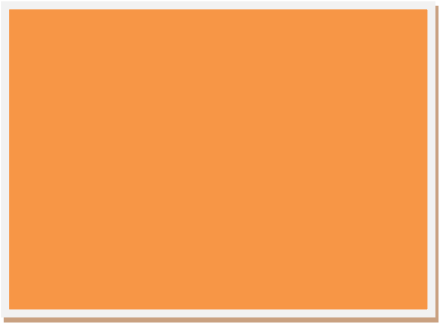

Rectangle

1. This is a rectangle.
2. It has 4 sides and 4 vertices.
3. Its opposite sides are equal.

3..

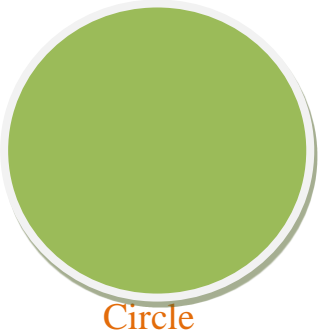

Circle

1. This is a circle.

2. It has no sides and no vertices

4..

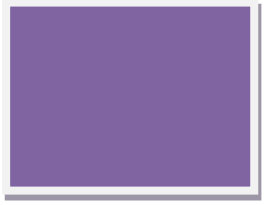

Square

1. This is a square.

2. It has 4 sides and 4 vertices.

3. Its all sides are equal.

Q-2. Write open or closed for the following figures –

1. 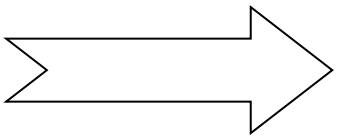

Closed

2. 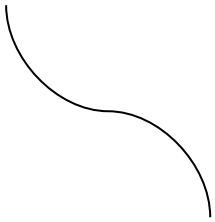

Open

3. 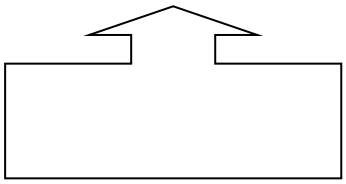

Closed

4. 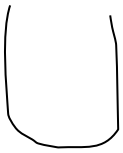

Open

Q-3. Complete the given table –

Object	No of plane faces	No of curved faces	No of edges	No of vertices
Cuboid	6	0	12	8
Sphere	0	1	0	0
cone	1	1	1	1
Cube	6	0	12	8
cylinder	2	1	2	0