PARAGON CONVENT SCHOOL

SECTOR – 24 B , CHANDIGARH

CH – 8 (FRACTION)

WORKSHEET

CLASS – 2 **SUB – MATHS**

Q- 1. Write the fraction for the shaded portion –

1. 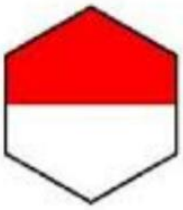 **= ----**

2. 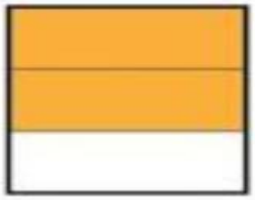 **= -----**

3.. 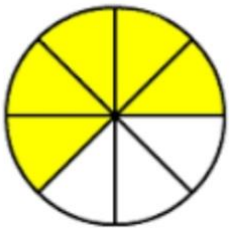 **= ------**

4. 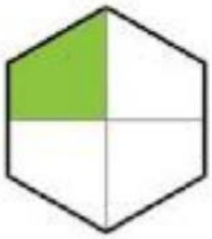 **= ------**

5. 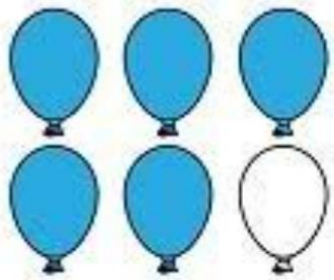 **= -----**

6. 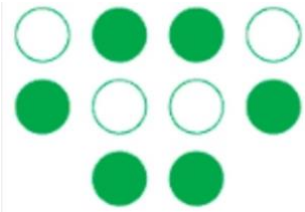 **= ------**

Q-2. Colour to show the given fraction –

1. 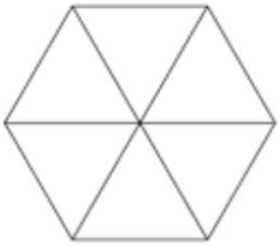 **= $\frac{3}{6}$**

2. 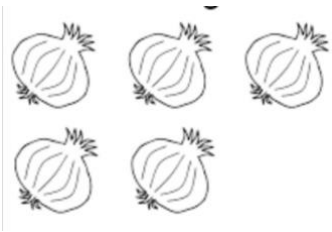 $= \frac{2}{5}$

3. 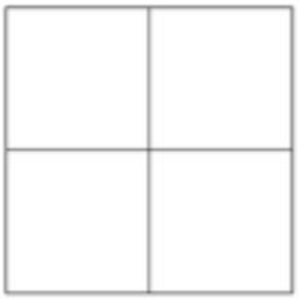 $= \frac{1}{4}$

4. 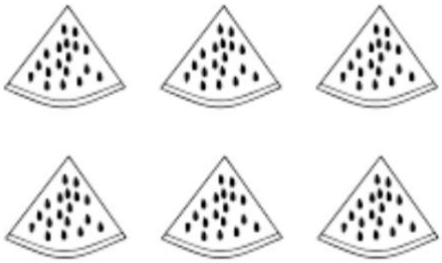 $= \frac{5}{6}$

5. 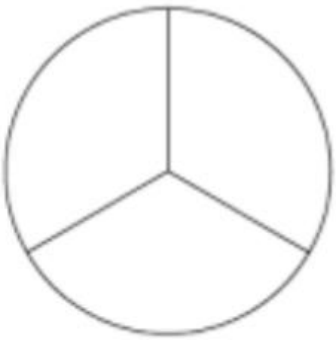 $= \frac{2}{3}$