EXERCISE – 17C

Q-1. Fill in the chart by reading the graph ---------- table .

Sol :

Days	Tally	Frequency
Monday		10
Tuesday		15
Wednesday		10
Thursday		15
Friday		15

Q-4. Make a bar graph for the following data –

Sol : a.

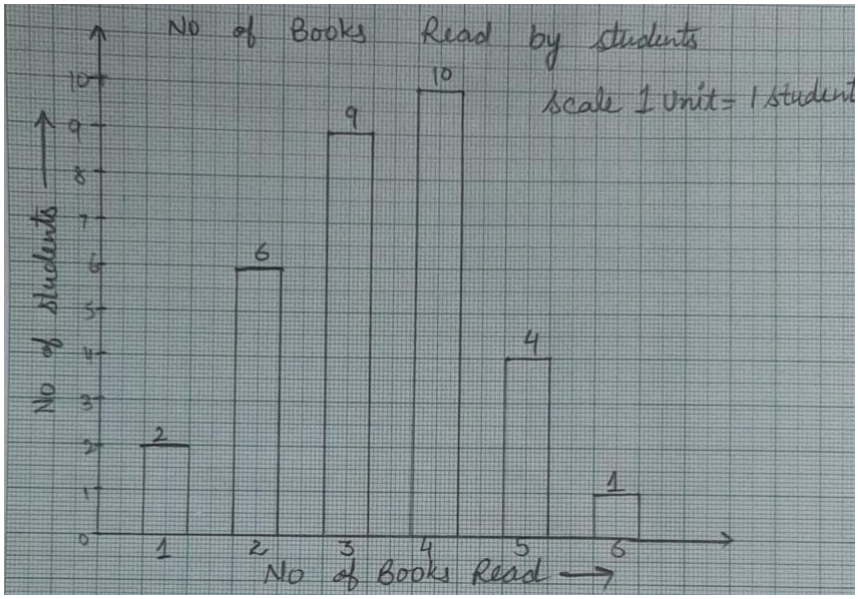

b. This is the daily routine of Shankar –

sol : 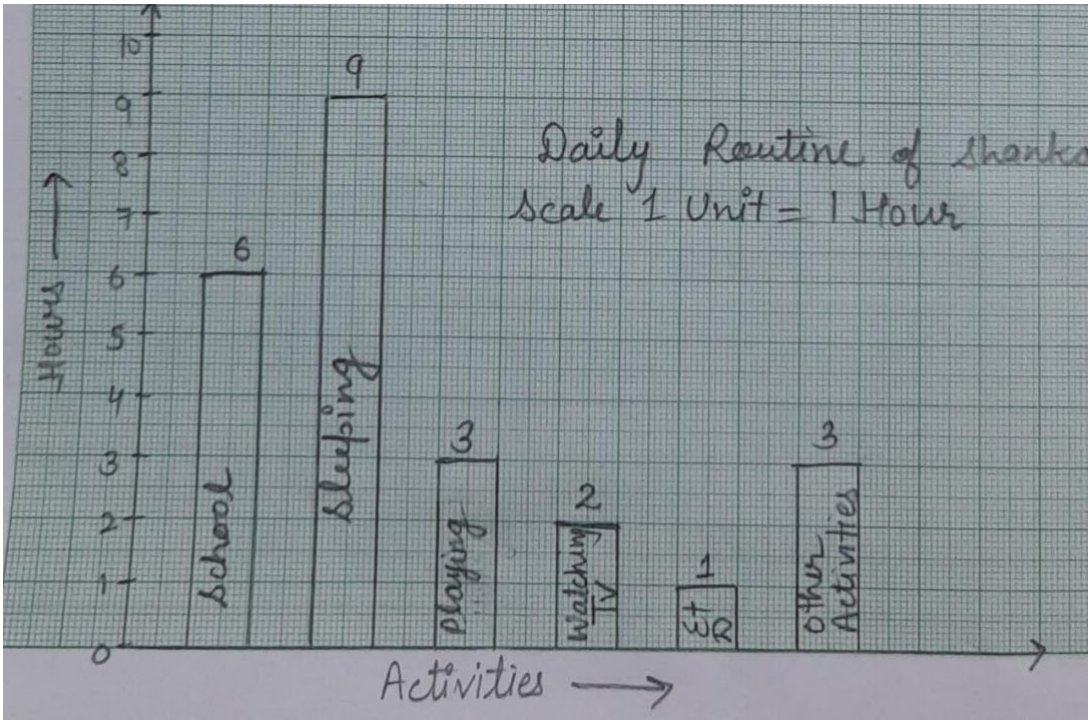

c. This is the result --------- 1 hour

sol : 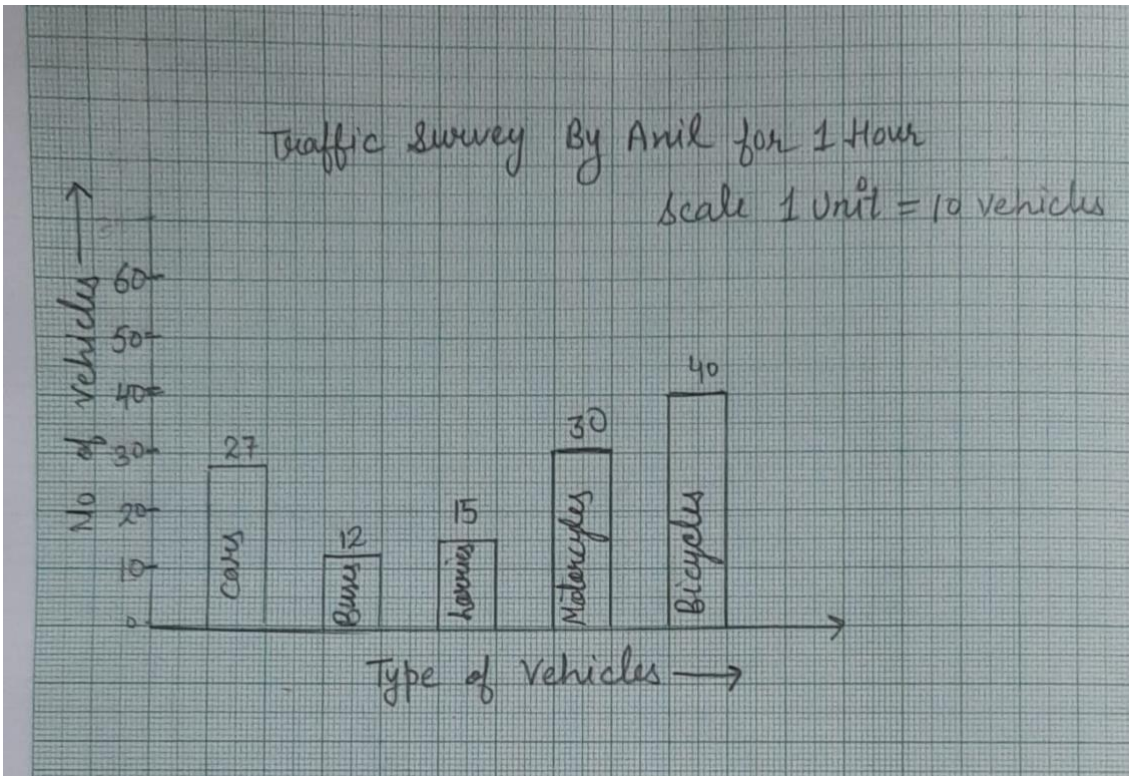

d. A big group of -------- below –

sol : 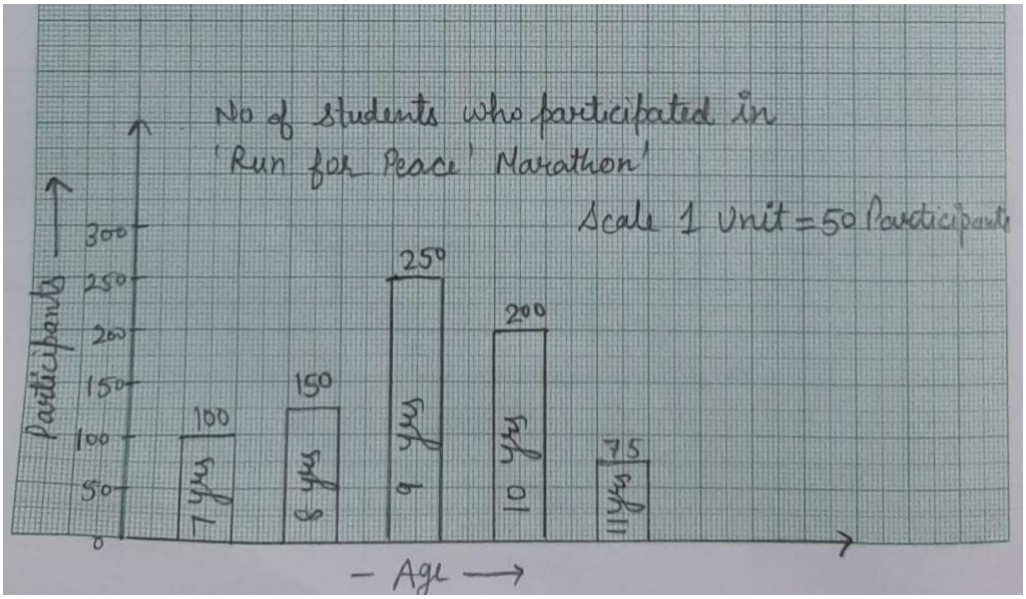
No of students who participated in
'Run for Peace' Marathon'
Scale 1 Unit = 50 Participants
Participants
300
250
200
150
100
50
0
100
150
250
200
75
7 yrs
8 yrs
9 yrs
10 yrs
11 yrs
Age